SOLVE THE ROOM

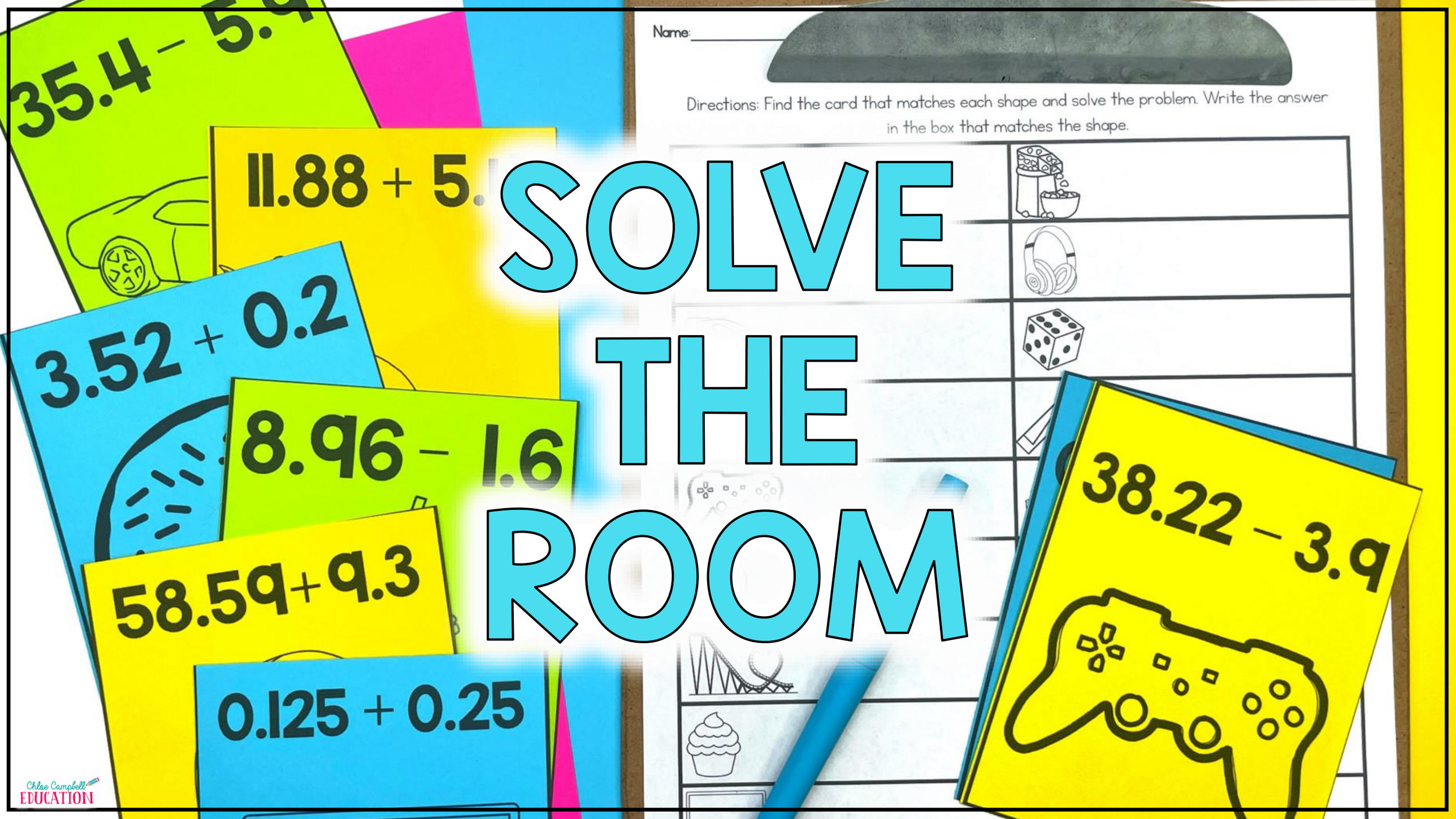

Chloe Campbell EDUCATION

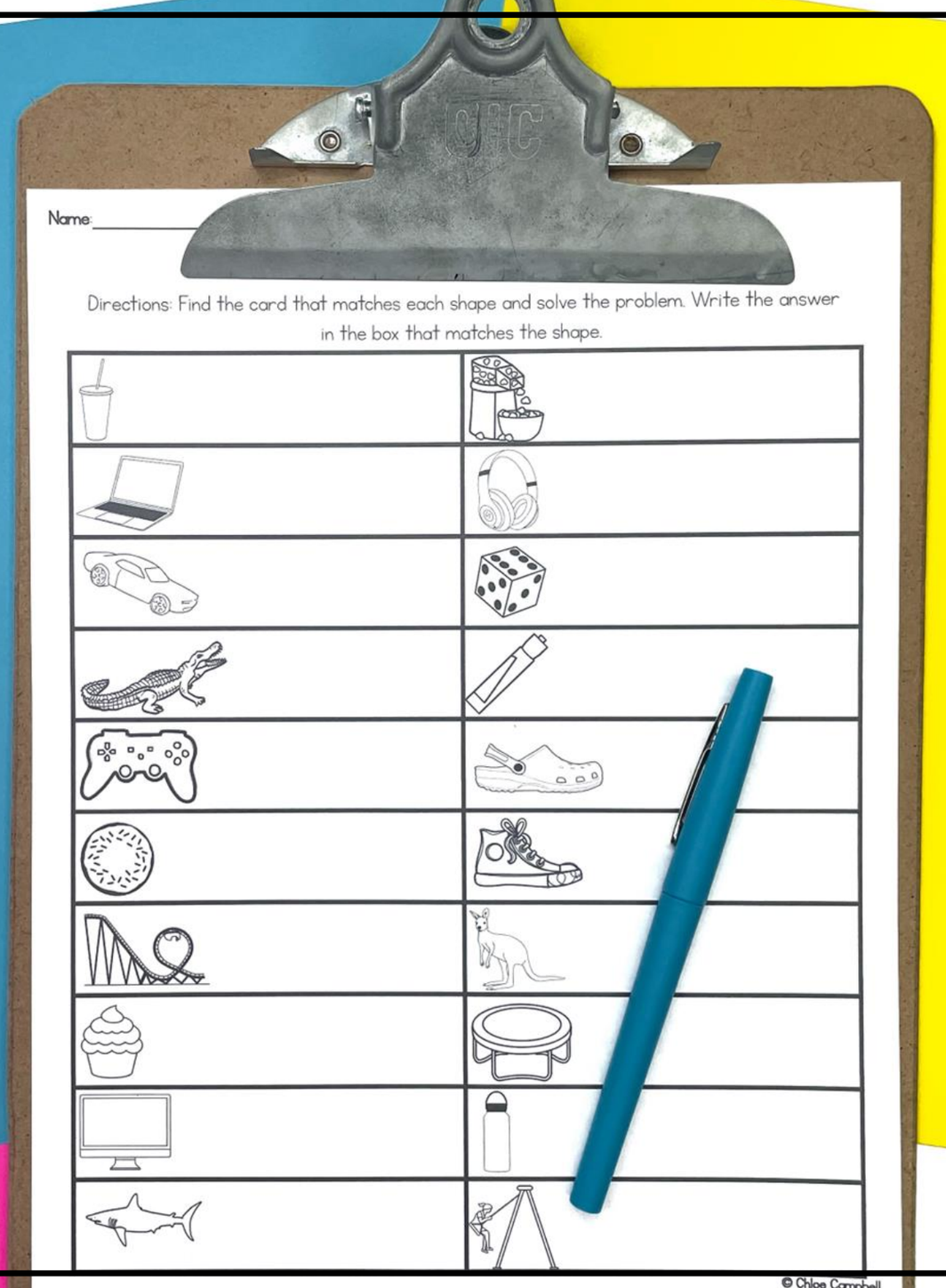

Students find problems around the room & write the answers on their recording sheet.

Chloe Campbell EDUCATION

Teacher Directions Included

Write the Room

Directions for Use:

- Print out each page. I recommend using cardstock.
- You can laminate the pages so they last longer.
- Cut out each card. There are a 4 to a page.
- Place cards around the room or tape cards to the walls.
- Give students a clipboard and they'll walk around the room to find the cards.
- Students will find the card that matches each shape and solve the problem. Write the answer in the box that matches the shape.
- If you'd like to challenge your students or keep them busy when they finish, ask students to create word problems that match the numbers.

© Chloe Campbell

Chloe Campbell EDUCATION

20 Problems

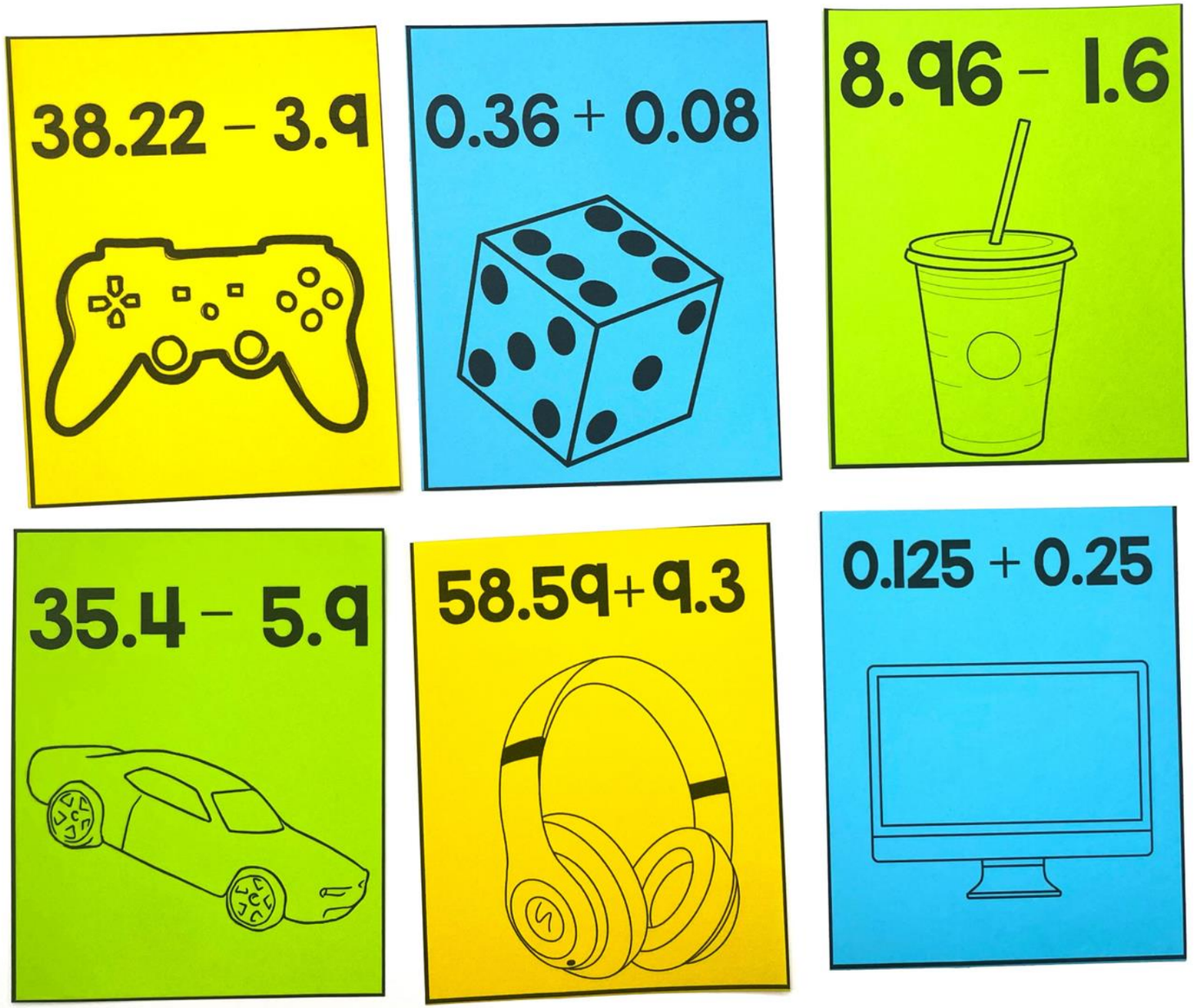

Chloe Campbell EDUCATION

Extension Activity

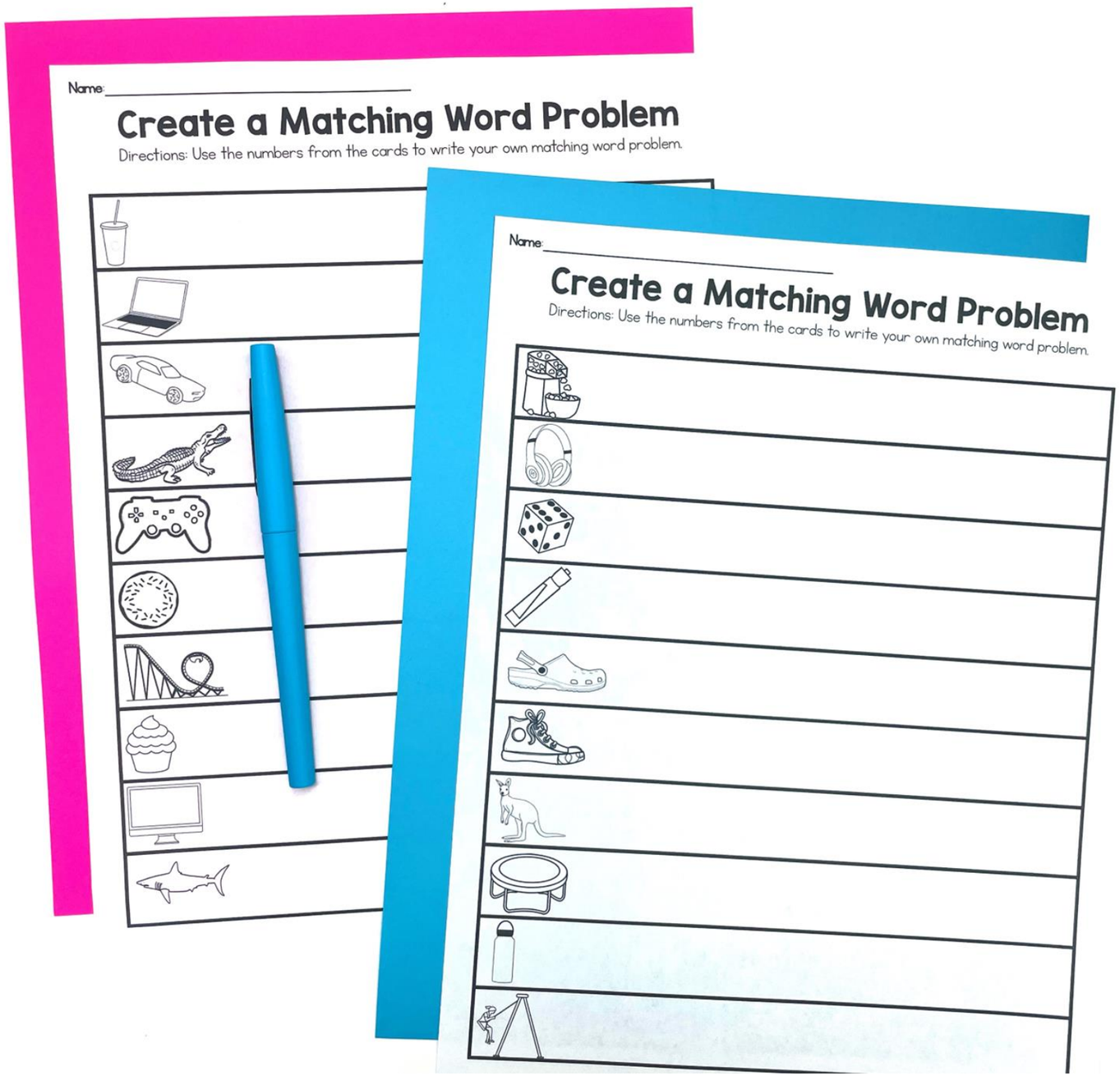

Students create a matching word problem.

Chloe Campbell EDUCATION

How to Use:

1. Print out each page. You can print on cardstock and/or laminate to help the cards last longer.
2. Cut out each card. There are 4 to a page.
3. Place the cards around the room or tape the cards to the walls, back of student chairs, doorways, etc.
4. Give students a clipboard. They'll walk around the room to find the cards.
5. Students will find the card that matches each shape. They'll solve the problem then write the answer in the box that matches the shape.

Answer Key Included

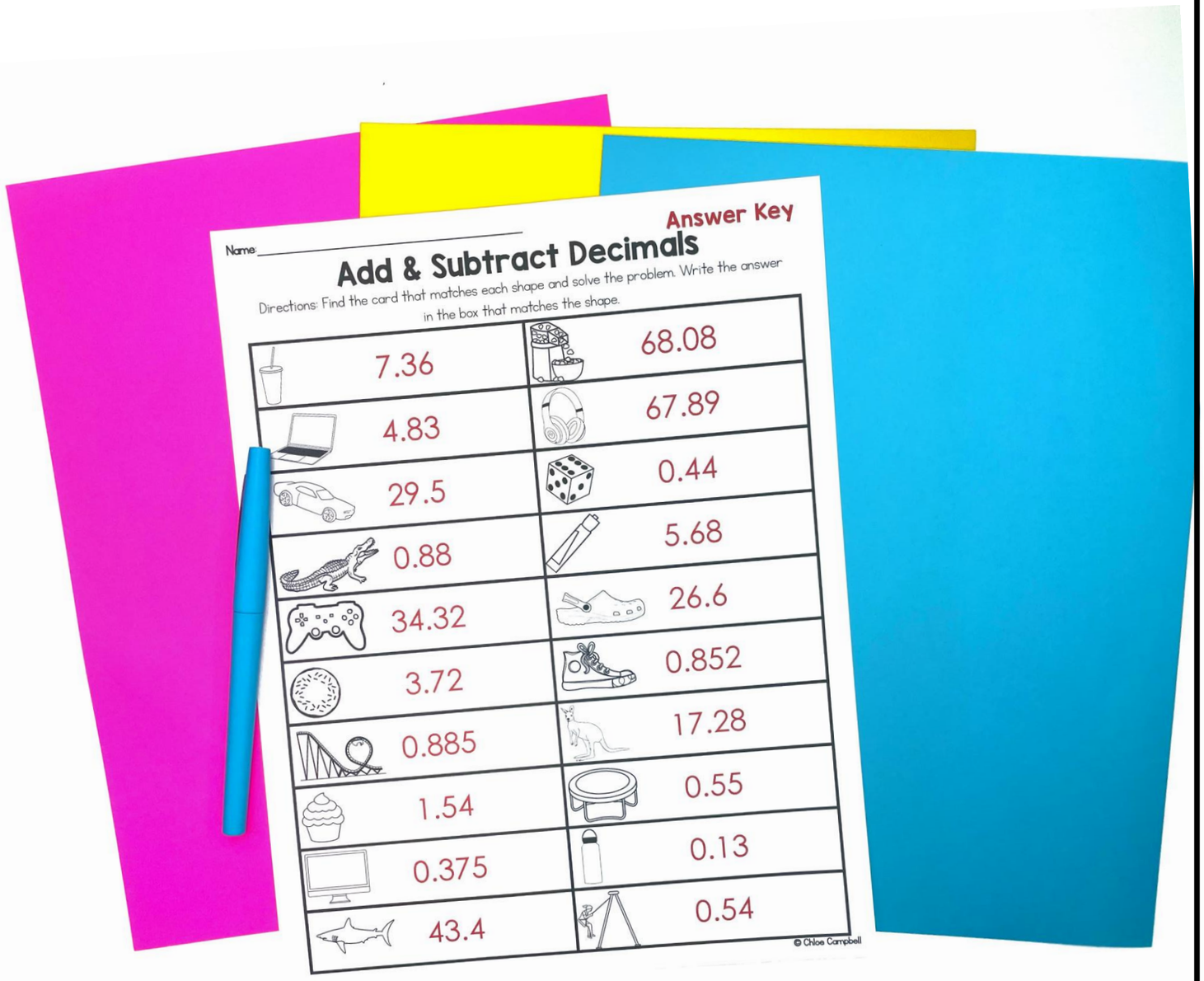

Chloe Campbell EDUCATION

Students are up and moving around the room while solving math problems. That's a WIN!

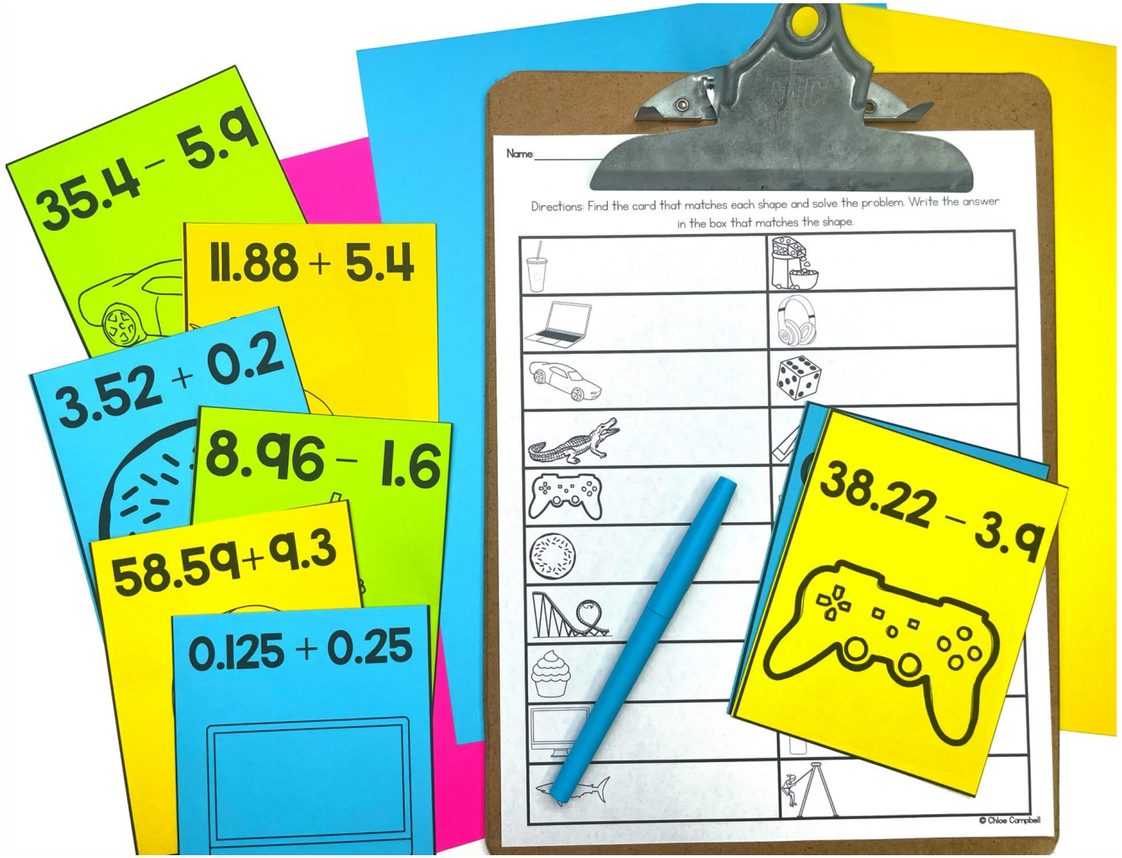

Purchase now to see student engagement increase in your classroom!

Chloe Campbell EDUCATION